Telling the Time

Match the minute hand to the example in the left-hand column, then complete the other columns to work out the time.

Minute Hand		Which number does the hour hand point to?	Time
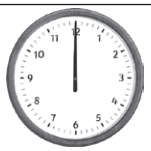	O'Clock		
Minute Hand		**Which number has the hour hand passed?**	**Time**
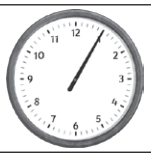	Five past		
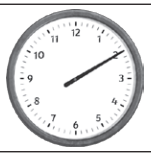	Ten past		
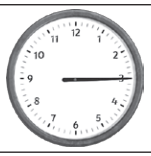	Quarter past		
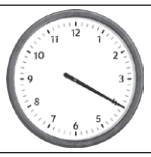	Twenty past		
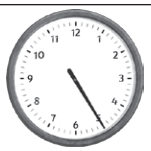	Twenty-Five past		
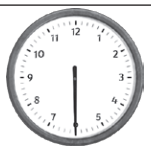	Half past		
Minute Hand		**Which number is ahead of the hour hand?**	**Time**
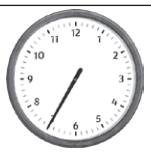	Twenty-Five to		
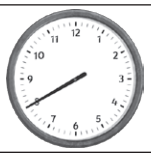	Twenty to		
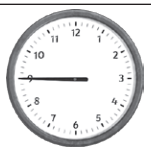	Quarter to		
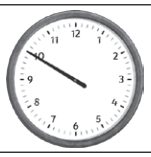	Ten to		
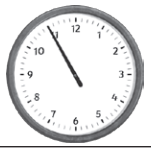	Five to		